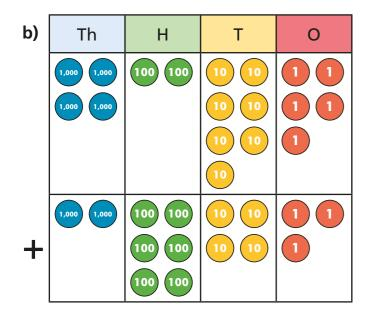
Add whole numbers with more than 4 digits (column method)



1 Complete the calculations.

\				
a)	Th	Н	Т	0
	1,000	100	10 10	1 1
			10 10	1 1
			10 10	
_	1,000	100 100	10	1 1
+	1,000			

	2	1	6	4	
+	3	2	1	3	
	5	3	7	7	



	4	2	7	5	
+	2	6	4	3	
	6	9	1	8	
		١			

2 Complete the column additions.

	7	4	3	5			7	4	3	5	
+	2	4	5	6		+	2	4	6	6	
	9	8	9	1			9	9	0	١	
			1					ı	- (
	7	4	3	5			7	4	3	5	
+	7		3	5		+	7	4	3	5	
+						+					

What do you notice about each addition?

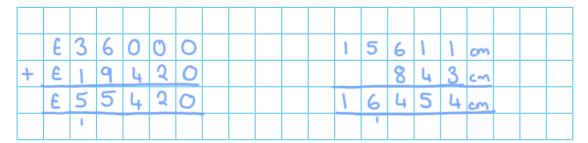
What stays the same? What changes?

Complete the additions. Use the place value chart to help you.


TTh	Th	Н	Т	0
10,000	1,000	100 100	10 10	1 1



- 4 Use the column method to work out the additions.
 - a) £36,000 + £19,420
- c) 843 cm + 15,611 cm



- **b)** 40,720 g + 6,872 g
- d) f17,320 + f6,009 + f34,871



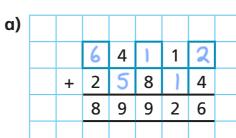
The table shows the number of home and away fans attending three football matches.

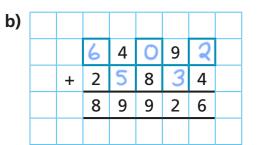
Match	Home fans	Away fans
1	53,640	12,930
2	42,630	18,340
3	35,480	32,490

Which match had the greatest total attendance?

3

6 Complete the additions.





7 Complete the additions.

8 Mr Hall has written these additions on the board.

Dexter's workings

Explain the mistakes that Dexter and Eva have made.



