24-hour clock



Here are some times.





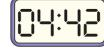
















a) Write the times into the correct part of the table.

am	pm
06:15	13:07
01:36	15:19
09:29	19:53
04:42	21:40
08:00	20:00

How did you know which time went where? Talk to a partner.

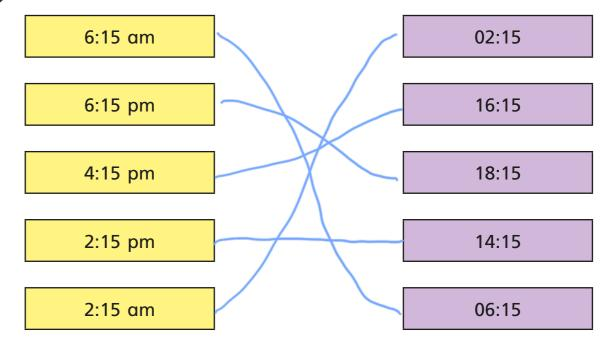


Which of the times from the table is this? 08:00

c) Scott goes to bed at 8:00 pm.


Which of the times from the table is this? 20:00

Match the times.

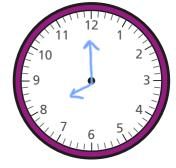


Alex is planning her day.

a)




I will go to school at 8 o'clock in the morning.



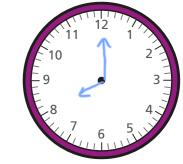
Show this time on each clock. Use 24-hour time on the digital clock.



b)



I will go to bed at 8:00 pm.



Show this time on each clock. Use 24-hour time on the digital clock.



What is the same about your answers to parts a) and b)? What is different? © White Rose Maths 2020

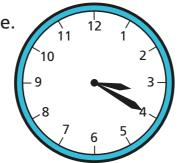




- 4 Complete the sentences.
 - a) 07:45 is quarter to 8 in the ______
 - b) 13:40 is twenty to 2 in the ______.
 - c) <u>08:25</u> is twenty-five past 8 in the morning.
 - d) 19:15 is quarter past 7 in the evening.
 - e) 15:45 is quarter to 4 in the Afternoon.

Rosie, Ron, Annie and Mo are telling the time.

It is 03:20





Annie

It is 15:20



Ron



It is 3:20 pm.

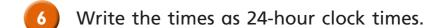


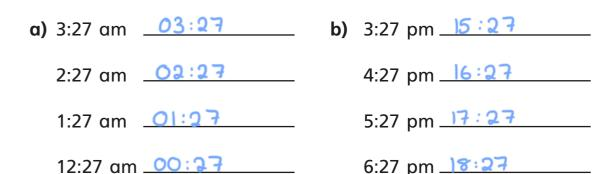
Mo

Who is correct? Circle your answer.

Rosie Ron Annie Mo can't tell

Talk about it with a partner.







B Dexter wants to watch a programme at 6:00 pm. He looks at his clock and it shows this time.





Is Dexter correct? No

Talk about it with a partner.







